荃 灣 商 會 學 校　　姓名：_____

四年級　數學科　　班別：_____

停課工作紙（四十三）　　日期：_____

用虛線畫出以下各對稱圖形的<u>所有</u>對稱軸。

1.

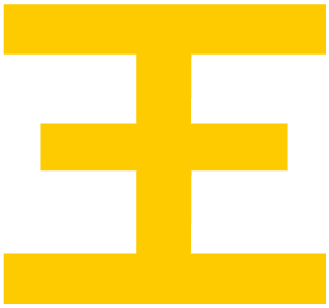

2.

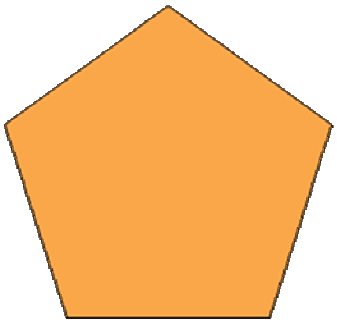

3.

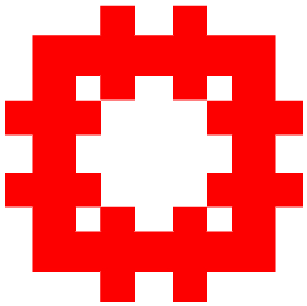

把對稱圖形圈出來，並用虛線畫出<u>所有</u>對稱軸。

4.

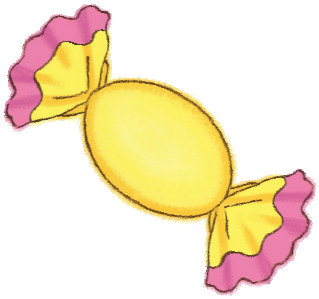

5.

6.

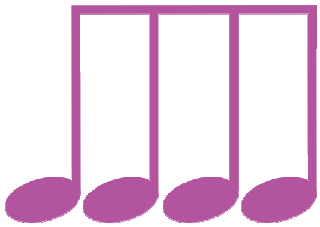

7. 把代表對稱圖形的英文字母寫在橫線上。並用虛線畫出<u>所有</u>對稱軸。

A

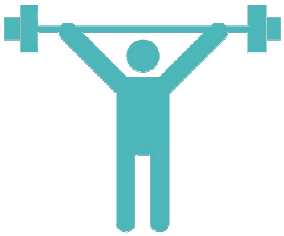

B

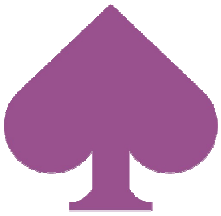

D

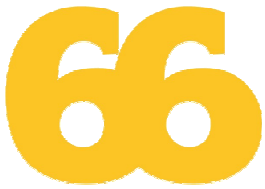

C

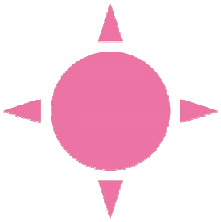

答案：_____